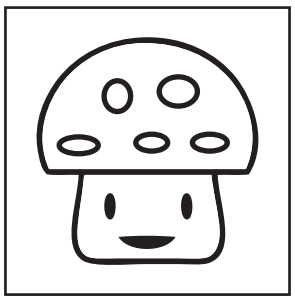

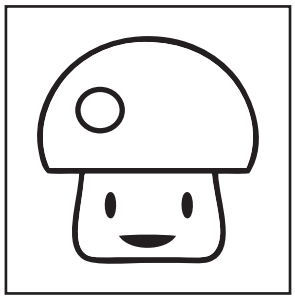

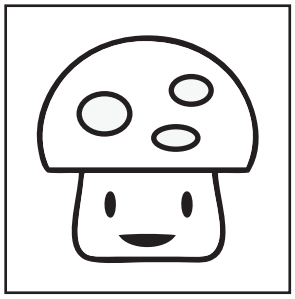

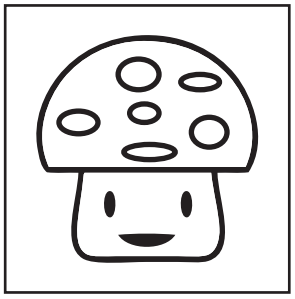

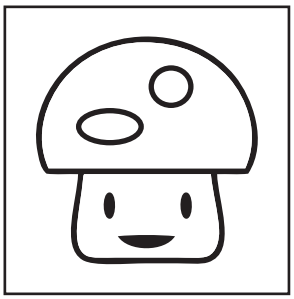

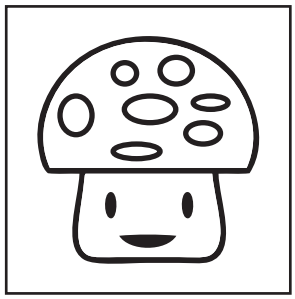

Hoeveel stippen zie je op de paddestoel?
Trek een lijn naar het goede cijfer.

1

3

5

7

6

2